Addition Story Problems

Fully aligned to the new Common Core Standards K.OA.1 & K.OA.2

Tad's Bug Jar

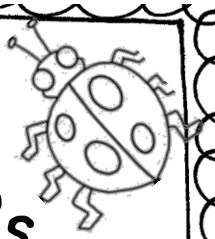

Tad put 5 ladybugs in his bug Jar. Tad's sister put 3 more ladybugs in Tad's jar. How many bugs does Tad have in all?

My Picture:

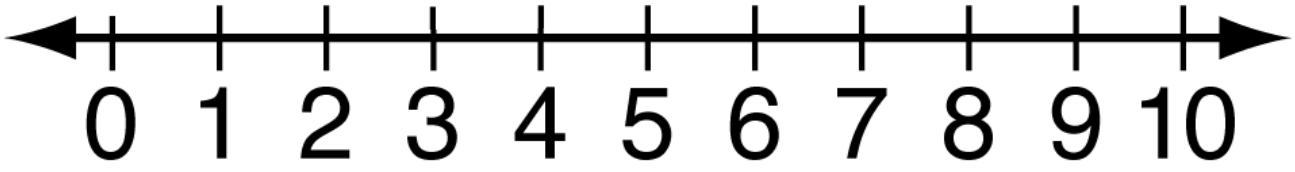

My Number Line:

My Equation:

_____ + _____ = _____

My Answer:

_____ bugs

Frosty's Buttons

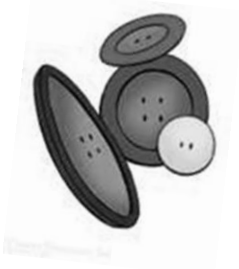

Jack put 3 buttons on Frosty. Ben put 3 more buttons on Frosty. How many buttons are on Frosty in all?

My Picture:

My Number Line:

0 1 2 3 4 5 6 7 8 9 10

My Equation:

_____ + _____ = _____

My Answer:

_____ buttons

Frog Splash

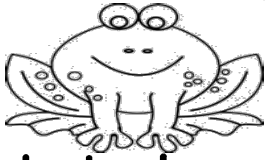

One sunny day 4 frogs jumped in the pond. Later that day 2 more frogs jumped into the pond. How many frogs are in the pond all together?

My Picture:

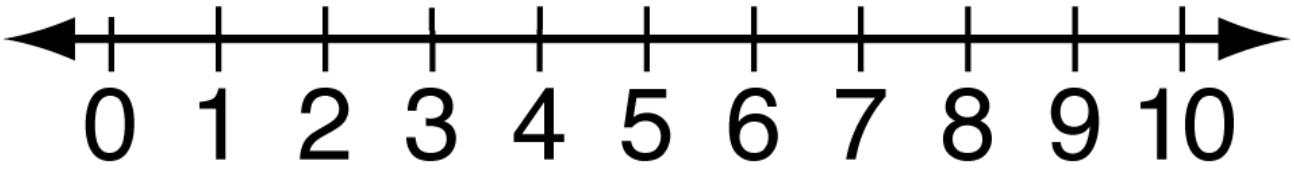

My Number Line:

My Equation:

_____ + _____ = _____

My Answer:

_____ frogs

Counting Cars

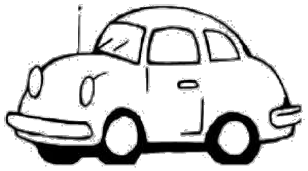

Kim saw 3 red cars pass by her house. Kim saw 3 blue cars pass by her house. How many cars did Kim see all together?

My Picture:

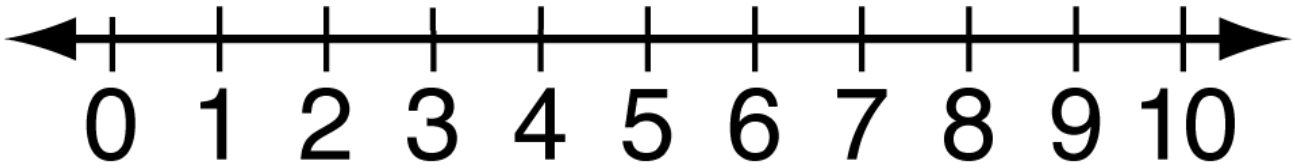

My Number Line:

My Equation:

_____ + _____ = _____

My Answer:

_____ cars

Name_____ Date_____

Lily Pad Addition

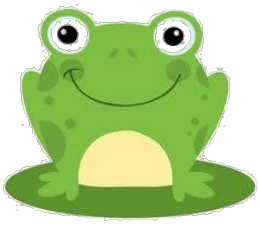

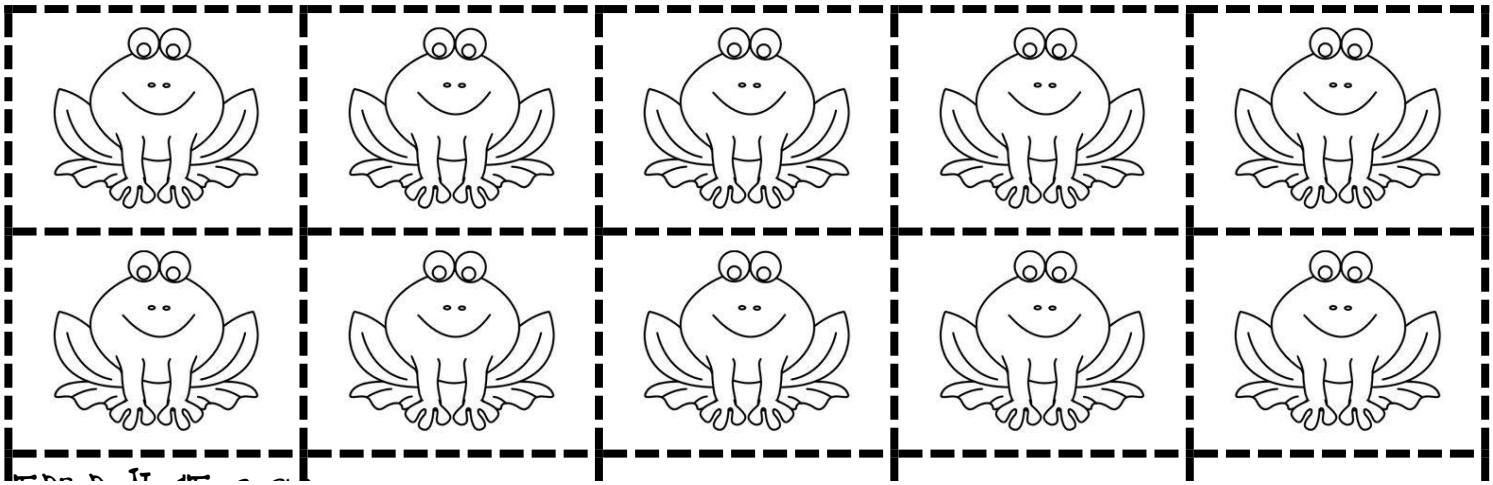

Directions: Use the frog picture cards to solve the addition problems.

1. 4 + 3 = _____ 2. 6+ 3 = _____

3. 4 + 1 = _____ 4. 6 + 4 = _____

5. 2 + 3 = _____ 6. 2 + 0 = _____

7. 6 + 1 = _____ 8. 7 + 2 = _____

9. 5 + 5 = _____ 10. 9 + 1 = _____

Name_____ Date_____

Diggin' For Bones

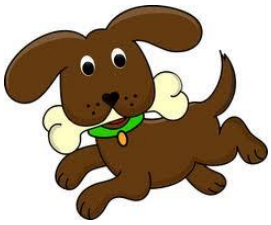

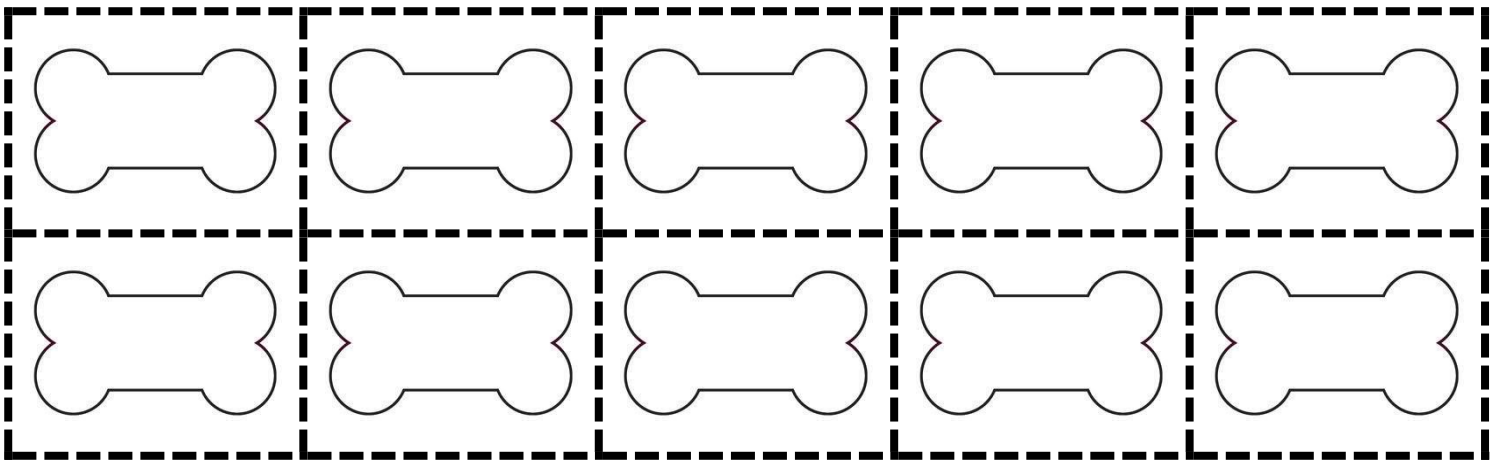

Directions: Use the bone picture cards to solve the addition problems.

1. 4 + 3 = _____ 2. 6+ 3 = _____

3. 4 + 1 =_____ 4. 6 + 4 = _____

5. 2 + 3 = _____ 6. 2 + 0 = _____

7. 6 + 1 = _____ 8. 7 + 2 = _____

9. 5 + 5 = _____ 10. 9 + 1 = _____

Thanks for downloading my freebie! If you are interested in this packet please visit my TPT store for additional packets!

Please visit my blog:

www.littlemindsatwork.blogspot.com

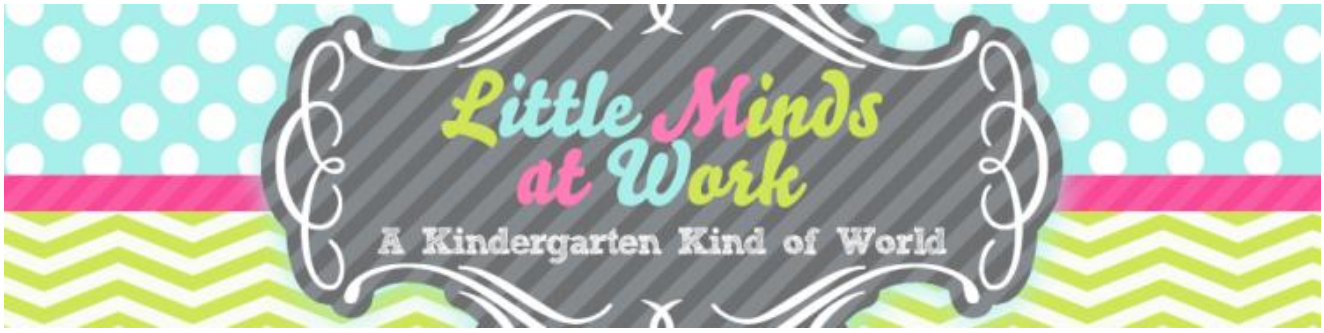

Fonts & Graphics:

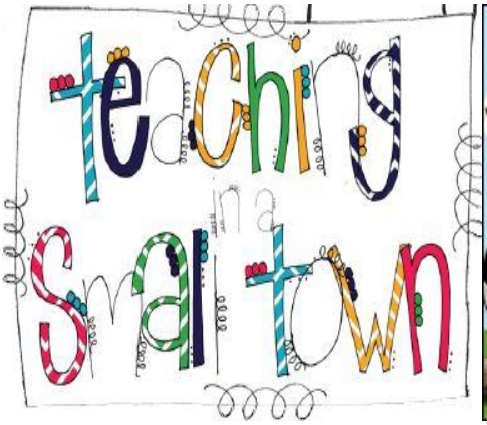

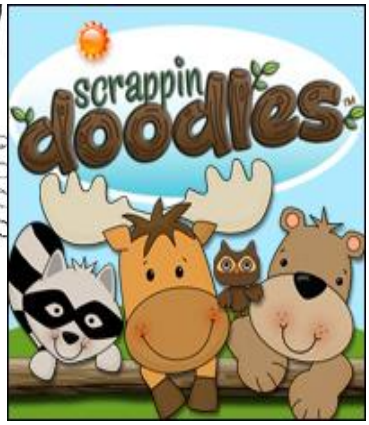

taradc87@hotmail.com